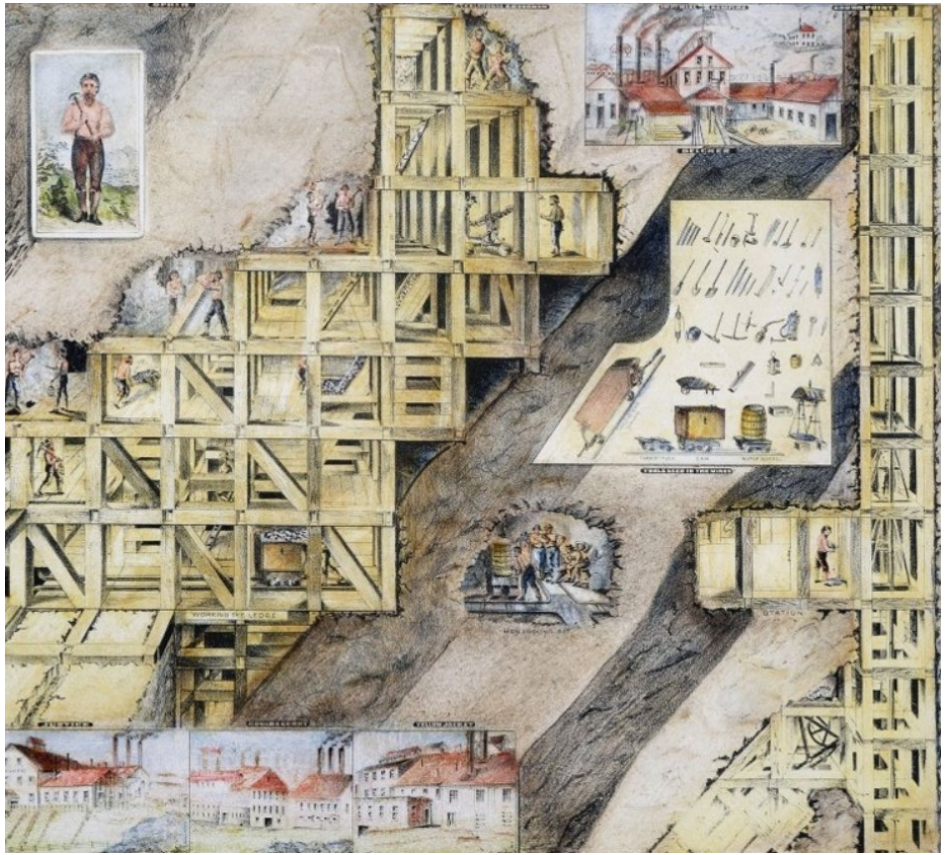

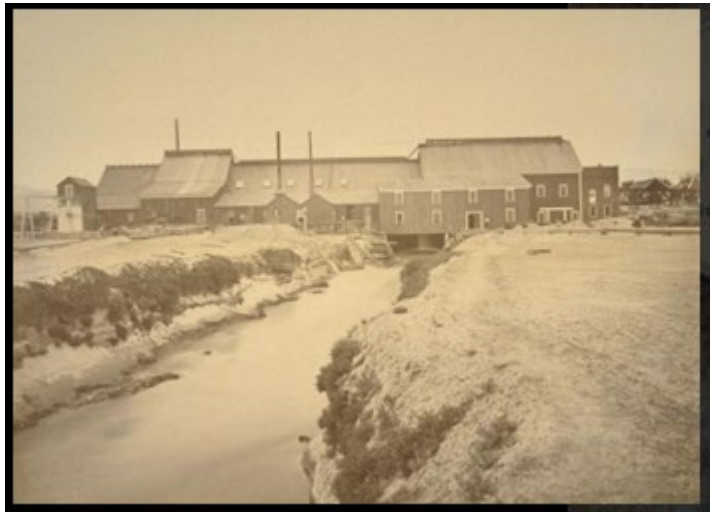

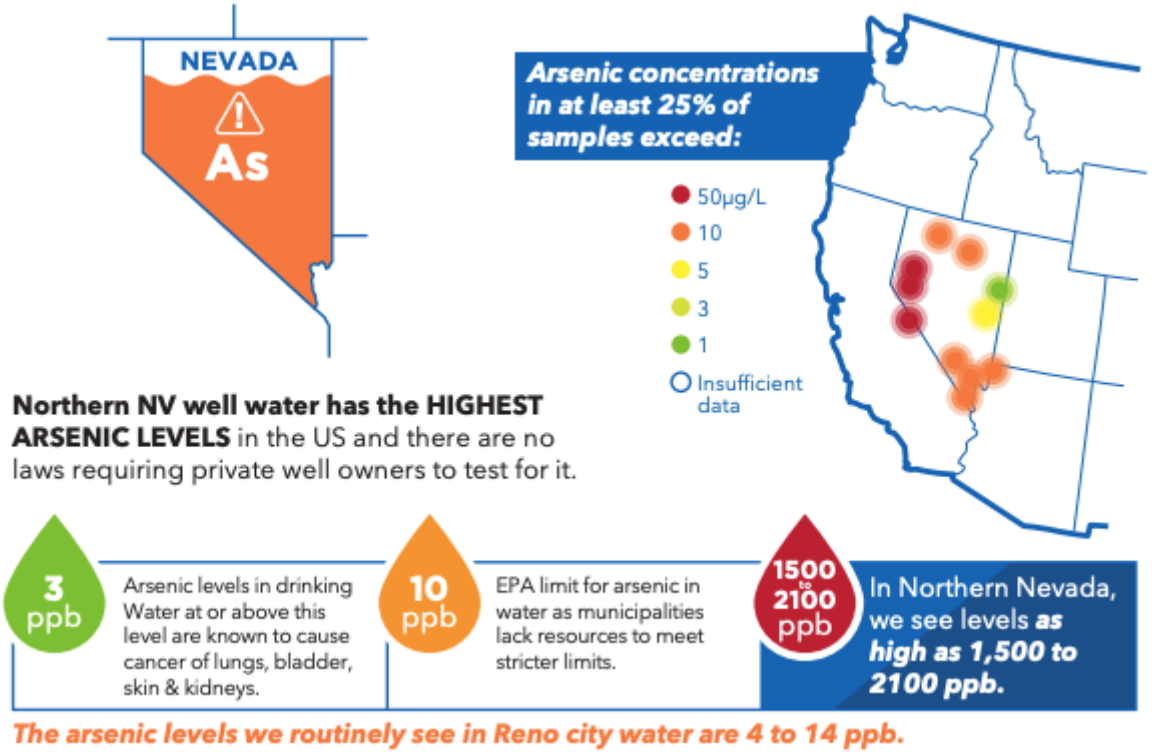

A) What do you notice? What do you think is happening along this river?

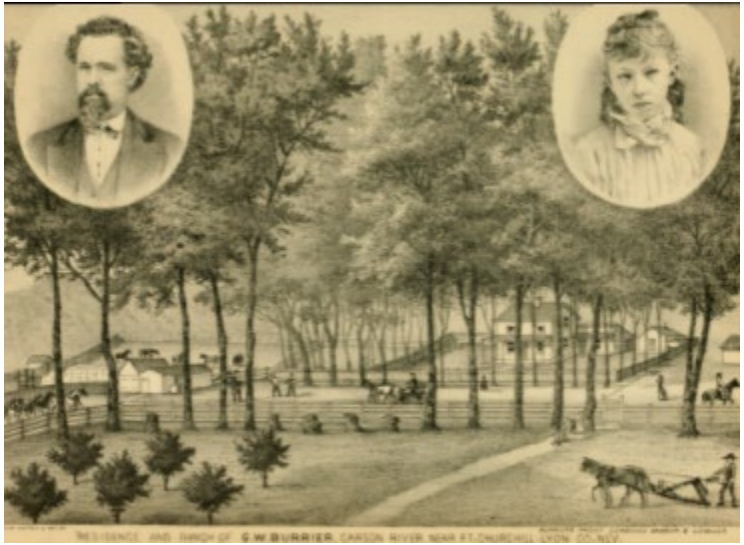

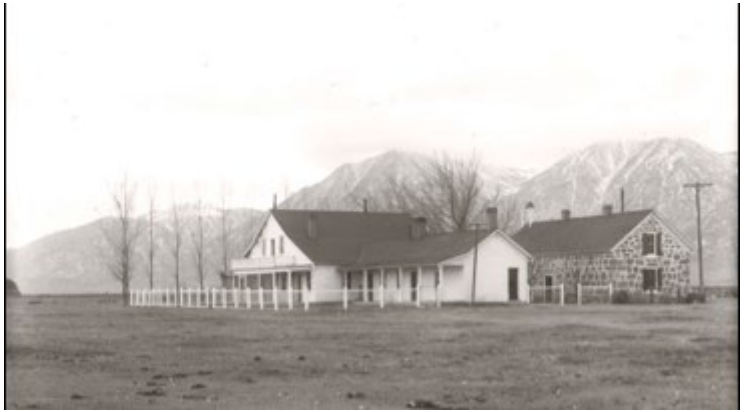

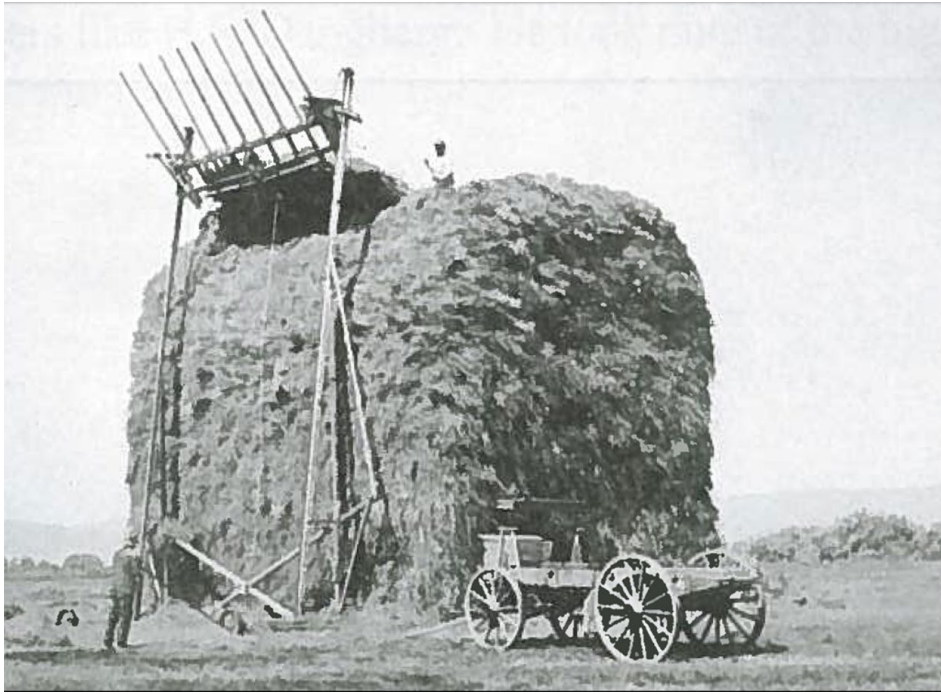

B) What do you notice? Where do you see high arsenic levels?

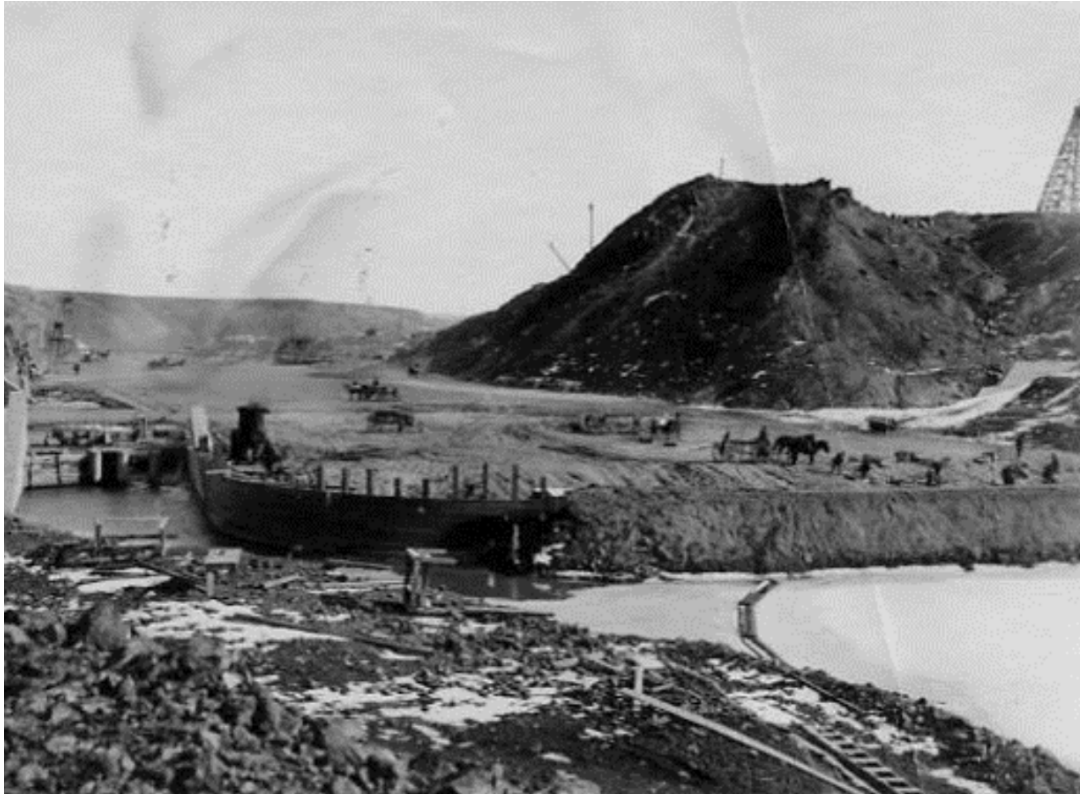

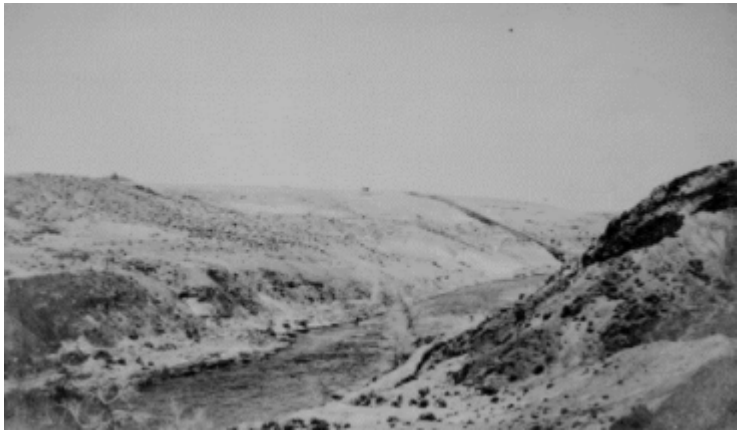

C) How might these images be related to each other?

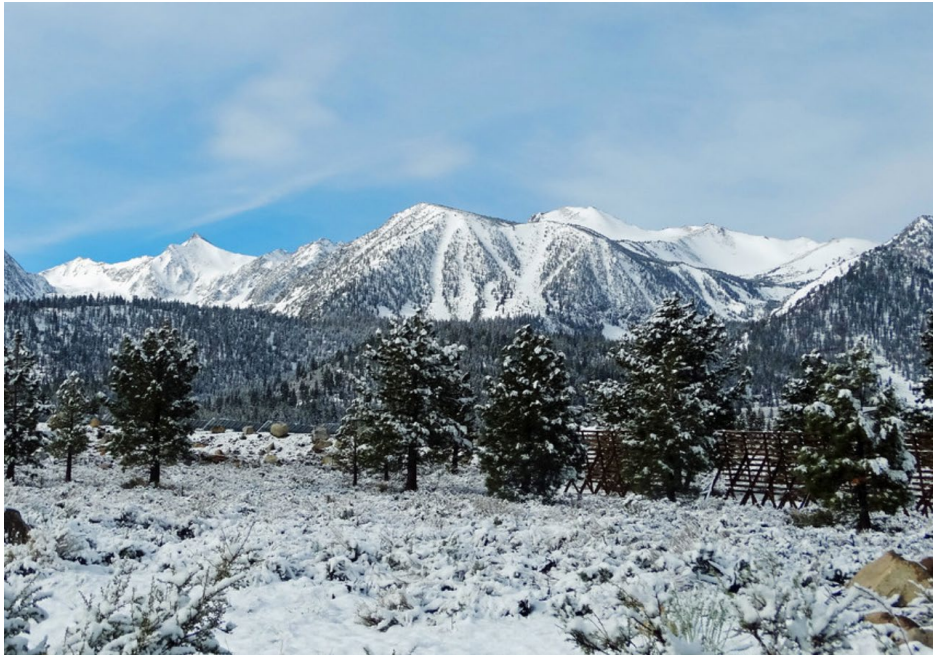

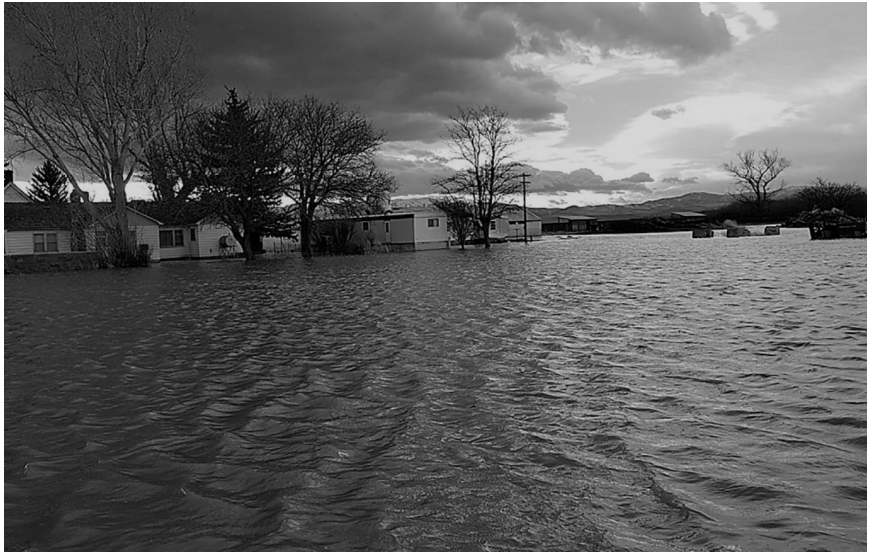

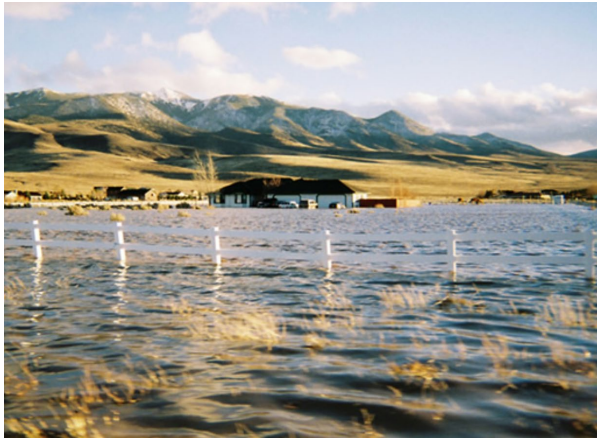

D) How do the images compare to each? How are they similar or different?

E) How are these images related to each other?